SHARP

Worksheet 2 – Measurement

Mathematical Literacy – Grade 11

1. Look at the pictures below and give the measurement and the appropriate unit of measurement for each picture.

a)

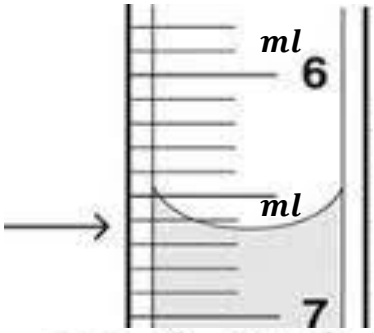

b)

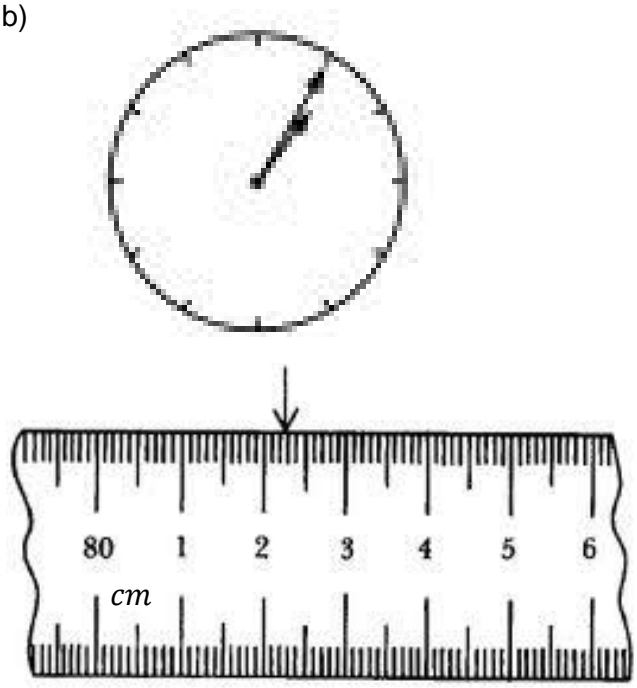

c)

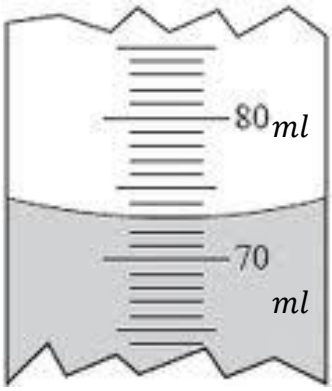

d)

e)

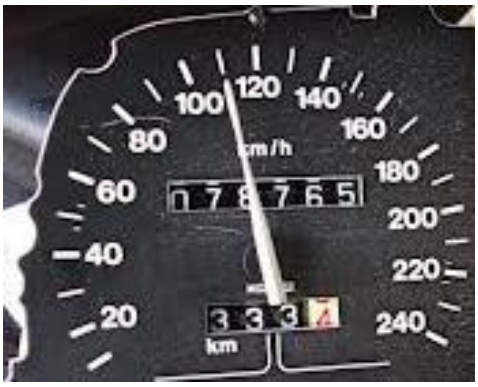

f)

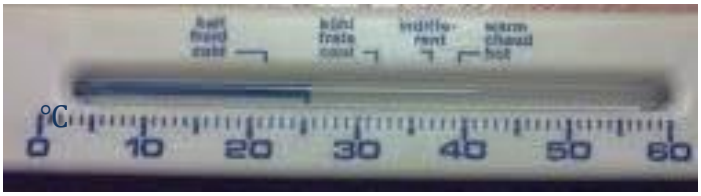

2. Convert the following quantities: (You can use the given formulae to help you where necessary)

$1\ l = 1000\ cm^3$ $1\ Kg = 2.20462\ pounds$

$°C = (°F - 32°) \div 1{,}8$ $°F = °C \times 1{,}8 + 32$ $1\ ton = 1000\ Kg$

a) $50\ g \rightarrow Kg$ b) $20\ cm \rightarrow m$

c) $0.61\ l \rightarrow ml$ d) $180\ °C \rightarrow °F$

e) $3\ cm^3 \rightarrow l$ f) $0.5\ tons \rightarrow g$

g) $18\ pounds \rightarrow Kg$ h) $20\ Kg \rightarrow tons$

i) $0.15\ Km \rightarrow mm$ j) $25\ l \rightarrow cm^3$

k) $0.805\ Kg \rightarrow g$ l) $255\ ml \rightarrow l$

m) $13\ °F \rightarrow °C$ n) $0.69\ Km \rightarrow m$

3. Convert the following units of time: (assume months have 30 days)

a) $13\ days \rightarrow hours$ b) $75\ days \rightarrow months$

c) $16\ minutes \rightarrow seconds$ d) $561\ 600\ minutes \rightarrow months$

e) $3\ years\ 3\ months \rightarrow days$ f) $12\ 960\ 000\ seconds \rightarrow days$

g) $2\ 073\ 600\ seconds \rightarrow hours$ h) $144\ 540\ hours \rightarrow years$

i) $1\ 095\ days \rightarrow years$ j) $10\ years \rightarrow minutes$

4.

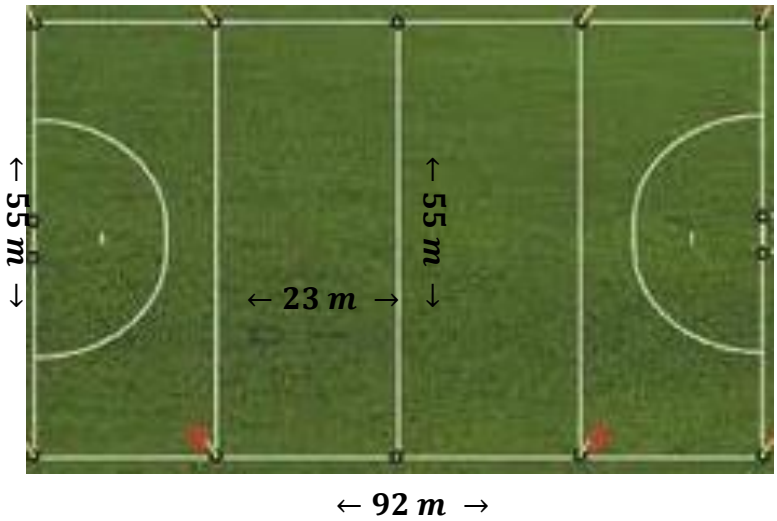

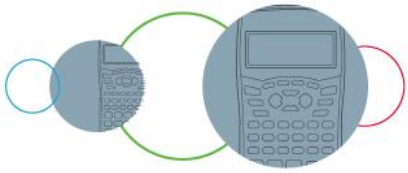

Greg, the grounds man at the Super Star Hockey Club, is asked to repaint the lines on the hockey field.

$\boldsymbol{radius\ of\ the\ D}$: $\mathbf{14.63\ m}$

a) Calculate the perimeter ($P = 2(l + b)$) of the hockey field.

b) Calculate the perimeter of the D (semi-circle that marks the goal scoring area). Use the formula $P_{semi\ circle} = \pi r$.

c) What is the total length of the lines he has to paint for one field?

d) Greg is asked to paint four fields, what is the total length of the lines he has to paint?

5. The Ngobeni family uses $x\ litres$ of water per day. Use the given information to answer the following questions:

The Ngobeni family uses $3850\ ml$ *of water per day for cooking and drinking,* $90\ l$ *per day for bathing,* $105\ l$ *per day in the shower, they wash dishes in the sink which uses* $3100\ ml$*, they run two loads of washing which uses* $70\ l$ *of water per load, and they use* $76\ l$ *to flush the toilet.* $1\ Kilolitre = 1000\ litres$

a) How many litres of water do the Ngobeni family use per day?

b) How many litres of water are used when one person showers, if 3 people shower per day.

c) How many litres of water did the family use in the month of March? (assume they used the same amount of water every day)

d) If the family pay $R\ 5.56\ per\ Kl$ of water used, how much do they pay in March?

e) Suggest two possible ways for the Ngobeni family to save water.

6.

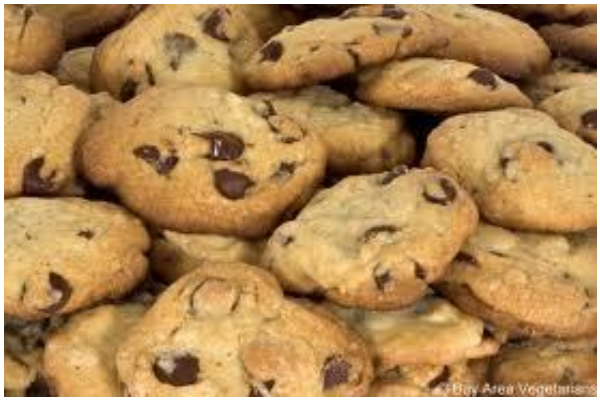

Janet wants to bake cookies; she decides to use the following recipe:

12 oz chocolate chips

8 oz caster sugar

1 tsp vanilla essence

12 oz plain flour

8 oz butter

2 eggs

Recipe makes 24 chocolate chip cookies

$1\ oz\ (ounce) = 28.3495\ grams$

a) Janet is not able to measure quantities in ounces, convert the recipe from ounces into grams.

b) If Janet wants to make 180 cookies, what should she multiply the recipe by to make the correct amount of cookies?

c) How many eggs would Janet use to make 180 cookies?

d) If Janet sold 48 of her chocolate chip cookies at R 5.00 each and it cost R 51.50 to make a batch of 24 cookies. How much profit did Janet make on the sale of the cookies?

e) What is the cost price of making 1 cookie?

f) Janet was asked to make one batch of cookies, and she sold each one for R 4.00. How much profit did she make on that batch of cookies?

7.

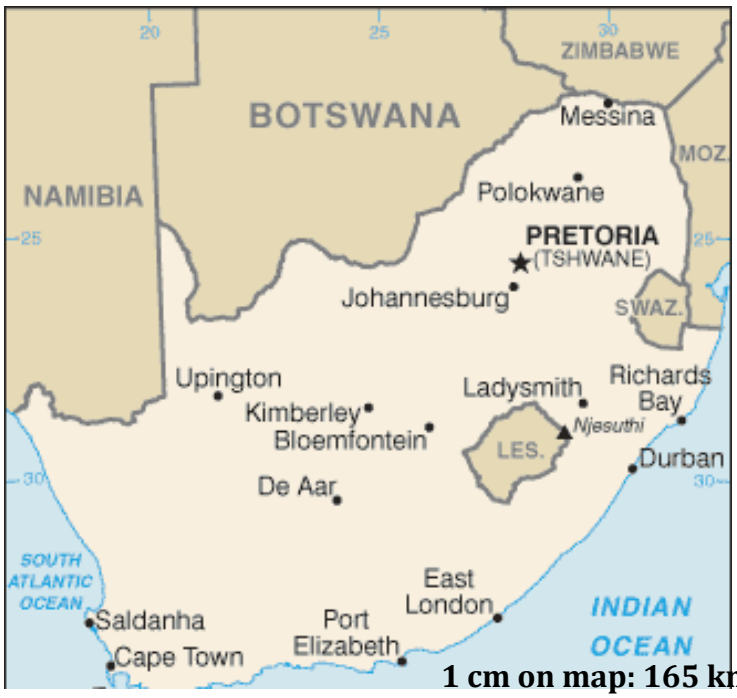

Use the map below to answer the questions that follow:

1 cm on map: 165 km on

a) How many Km are represented by $4.15\ cm$?

b) Measure how far Johannesburg is from Durban (in cm).

c) How far is Johannesburg from Durban (in km).

d) How far (in Km) is Cape Town from Port Elizabeth?

e) How far would I travel if I travel from Ladysmith to Bloemfontein and then to Johannesburg? (assume the route travelled is direct)

f) In reality driving from Ladysmith to Bloemfontein is a $423\ Km$ trip. This is larger than the number of kilometres measured in answer e) explain the reason for this.

g) If you live in Pretoria (Tshwane) and you wanted to visit De Aar, Durban, Polokwane, Richards Bay and Upington before returning home. In which order would you visit these towns and give a reason for this answer.

8.

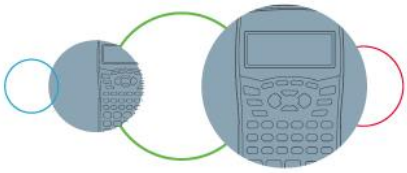

Gavin is asked to supply juice to a soccer team during half time and he decides to make the juice from a concentrate mix.

a) The concentrate that Gavin bought is made in a ratio of 5:1 (water to concentrate). How many ml of concentrate must Gavin add if he uses $180\ ml$ water?

b) How many ml of concentrate must Gavin use to make $3l$ of juice?

c) If each soccer player needs to drink $300\ ml$ of juice how many litres of juice does Gavin need to mix for 30 players?

d) If the juice concentrate costs $R\ 17.99\ per\ litre$ and Gavin is making juice for the 30 soccer players, how much does he spend on concentrate?

e) If Gavin decided to sell his juice at R 2.50 per cup and he sold 70 $(300\ ml)$ cups of juice. How much profit or loss did he make?