WorksheetCloud.com - Question Sheet

Subject: Grade 4 GEOGRAPHY

Topic: Social Sciences (Geography): Exam Term 4

Total Marks: 85

Question 1: True/False [2]

Tinned fruit is an example of a processed food.

TRUE	FALSE

Question 2: True/False [2]

People can only buy food from a shop.

TRUE	FALSE

Question 3: True/False [2]

The San people stored water in ostrich eggs.

TRUE	FALSE

Question 4: True/False [2]

Evaporation and condensation are the same process.

TRUE	FALSE

---

*Question 5

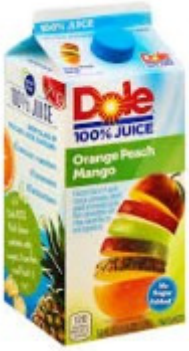

Figure 1: Squeezing

refers to the following graphic*

Question 5: True/False [2]

From this picture, we can tell that a way of processing food is by squeezing the fruit to get the juice out.

TRUE	FALSE

Copyright EvaluNet (Pty) Ltd. All rights reserved.

Question 6: Multiple Choice [4]

Which food item is an unprocessed food item?

- **A** jam
- **B** raisins
- **C** can of beans
- **D** apple

Question 7: Multiple Choice [4]

Which one is not an example of a processed food?

- **A** tinned peaches
- **B** carrots
- **C** dried fruit
- **D** apple juice

Question 8: Multiple Choice [4]

What is the name given to the process of cleaning and reusing water?

- **A** recycling
- **B** reusing
- **C** reducing
- **D** clean water

Question 9: Multiple Choice [4]

A benefit of having your own food garden is ... .

- **A** you spend less money buying food.
- **B** you have a lot more work to do.
- **C** you never have to go to the shops.
- **D** gardening is relaxing.

*Question 10

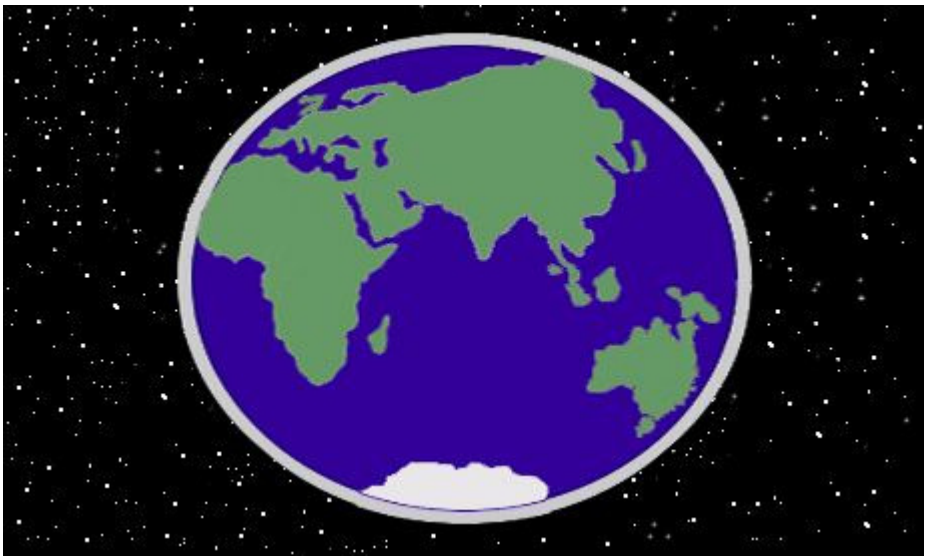

Figure 2: earth - aarde

Question 10: Multiple Choice [4]

refers to the following graphic*

Copyright EvaluNet (Pty) Ltd. All rights reserved.

Most of the water on Earth is found in the ... .

- **A** streams
- **B** rivers
- **C** dams
- **D** oceans

Question 11: Multiple Choice [4]

Water Week, in South Africa, takes place in ... .

Name the month of the year.

- **A** March
- **B** April
- **C** May
- **D** June to August

Copyright EvaluNet (Pty) Ltd. All rights reserved.

Question 12: Multiple Choice [4]

Water is used for irrigation. The word 'irrigation' means ... .

- **A** the water used in bathing
- **B** the water used to grow crops
- **C** the water used for drinking
- **D** the water used to wash and provide a drink for farm animals

Question 13: Write Your Answer [3]

Chocolate is a processed food.

What food process is used when making chocolate?

Question 14: Write Your Answer [3]

What is the name of the chemical added to water to kill germs and ensure that the water is clean?

Question 15: Write Your Answer [3]

Choose the correct answer:

Statistically the most water is used (on lawns / in baths).

*Question 16

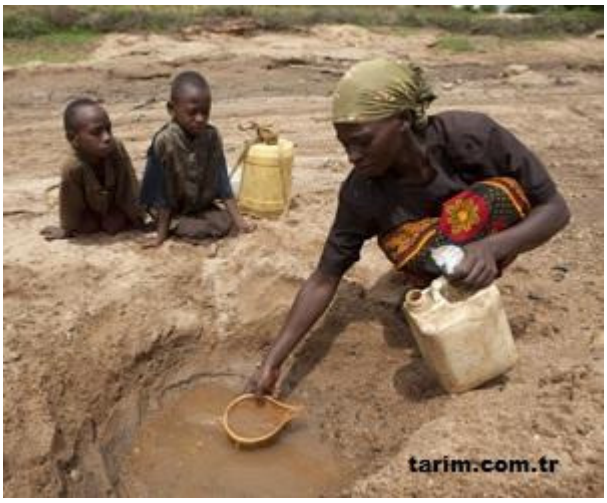

Figure 3: drought water

Question 16: Write Your Answer [3]

refers to the following graphic*

Copyright EvaluNet (Pty) Ltd. All rights reserved.

A period of prolonged dryness (with no rain) that causes extensive damage to crops, or prevents their successful growth, is called a ... .

*Question 17

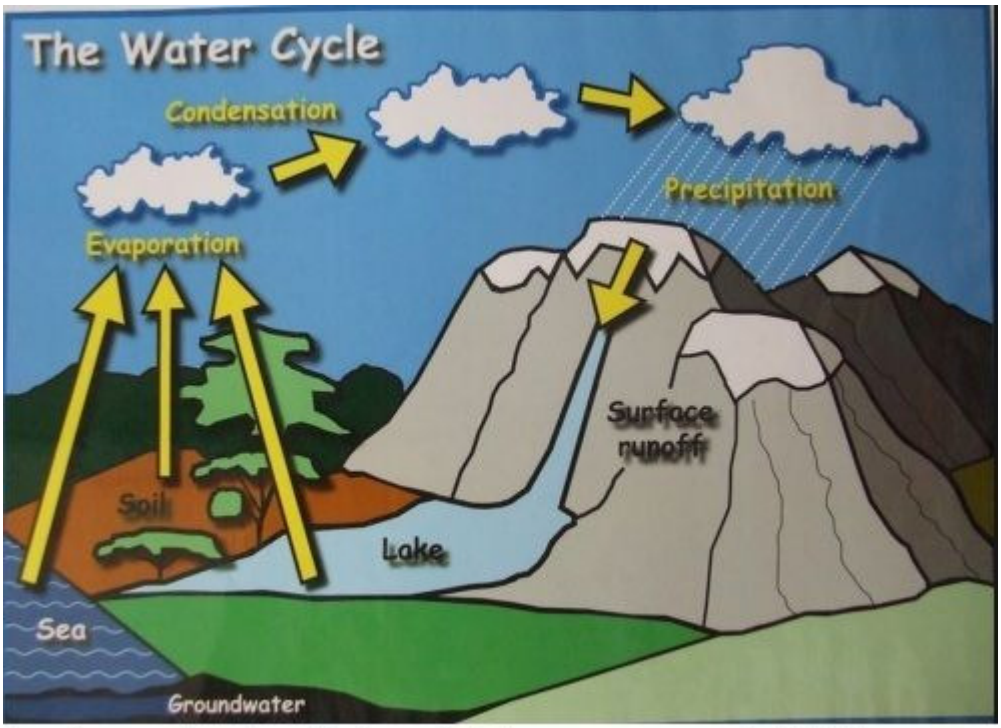

refers to the following graphic*

https://www.google.co.za/search?q=factors+that+influence+temperature+and+rainfall&biw, July, 2014

Figure 4: water cycle updated

Question 17: Write Your Answer [3]

As water goes through the hydrological cycle it can take the form of a solid, liquid or ... .

Copyright EvaluNet (Pty) Ltd. All rights reserved.

Question 18: Write Your Answer [3]

We need to look after/preserve/save water. Another term for this is that we must ... water.

*Question 19

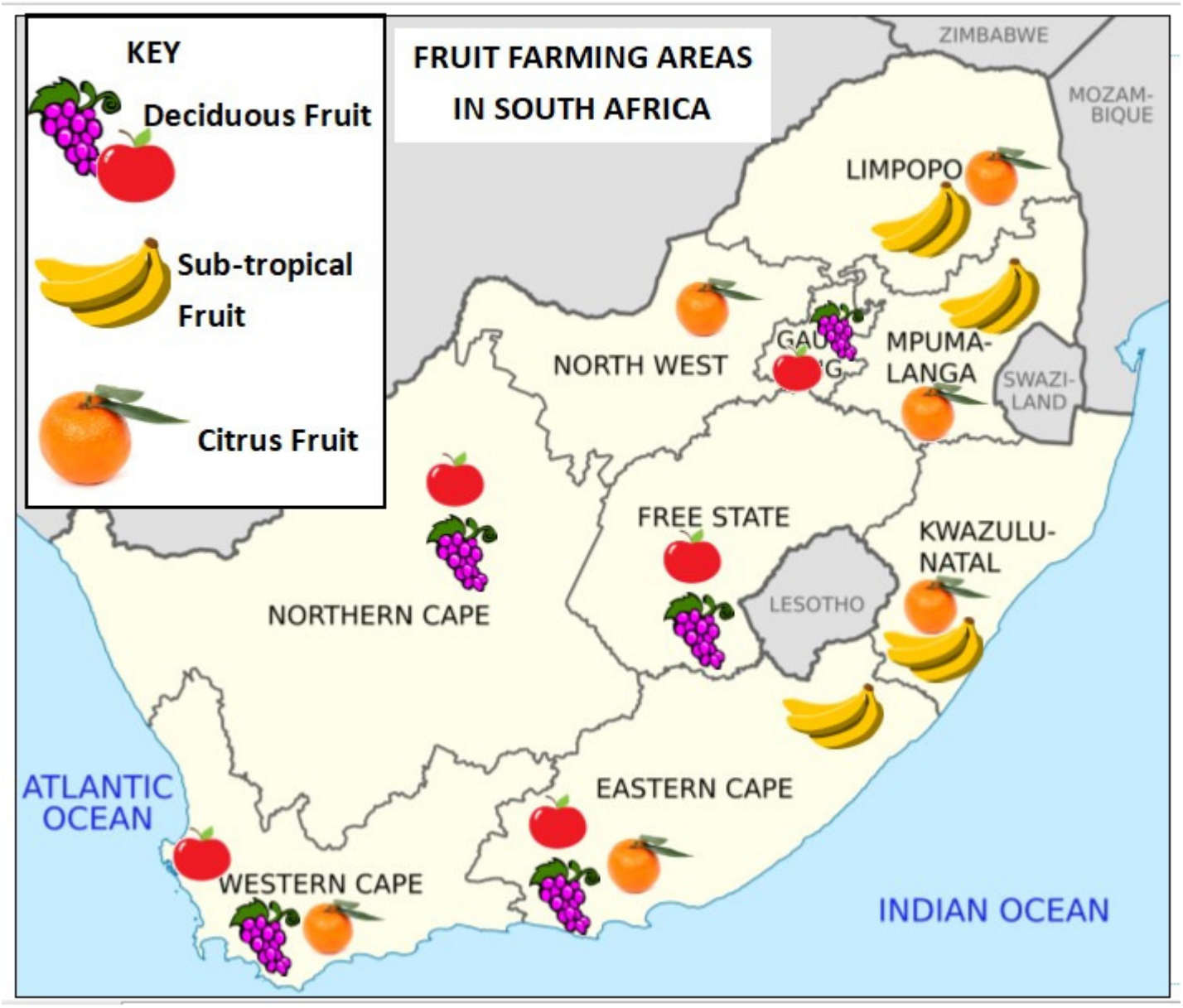

Figure 5: Fruit farming

Question 19: Write Your Answer [3]

refers to the following graphic*

This province grows all three types of fruit.

Copyright EvaluNet (Pty) Ltd. All rights reserved.

Question 20: Fill In The Blanks [6]

Water from rivers, lakes or (1) is not always (2) . Water must be (3) before it is safe to drink.

1		2	
3			

- oceans
- recycled
- dirty
- purified
- dams
- clean

Question 21: Fill In The Blanks [4]

Trees that lose their leaves during the (1) grow (2) fruit.

1		2	

- Summer
- Citrus
- Winter
- Deciduous
- Spring
- Sub-tropical
- Autumn

Question 22: Fill In The Blanks [4]

Water is used on (1) to grow plants, in (2) to generate electricity and in many processes in factories.

1		2	

- power stations
- homes
- dams
- mines
- farms

Question 23: Fill In The Blanks [4]

Complete: (1) water, from our showers and sinks, can be used (2) .

1		2	

- black
- grey
- for drinking
- to water gardens

*Question 24

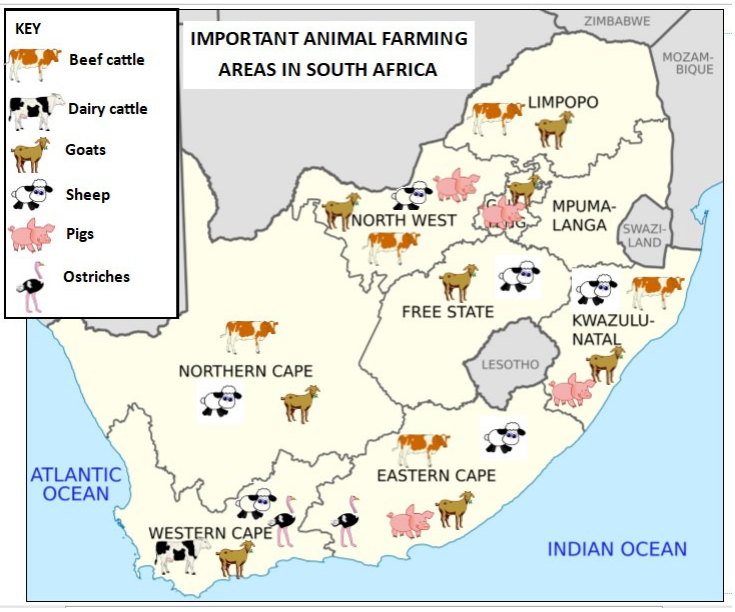

Figure 6: Animal Farms

refers to the following graphic*

Copyright EvaluNet (Pty) Ltd. All rights reserved.

Question 24: Fill In The Blanks [4]

The stock farmers in the Limpopo Province farm with (1) and (2) .

Give your answers in alphabetical order.

1		**2**	

- beef cattle
- dairy cattle
- goats
- sheep

---

*Question 25

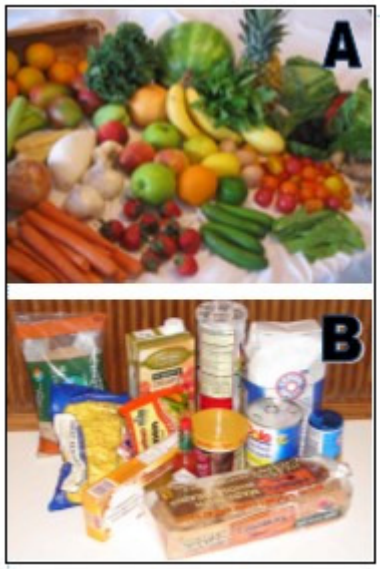

Figure 7: Processed and unprocessed food

refers to the following graphic*

Copyright EvaluNet (Pty) Ltd. All rights reserved.

Question 25: Fill In The Blanks [4]

The food in picture A is (1) food, while the food in picture B is (2) food.

1		**2**	

- processed
- unprocessed

25 Questions, 9 Pages

Copyright EvaluNet (Pty) Ltd. All rights reserved.